3.091 – Introduction to Solid State Chemistry

Lecture Notes No. 9

DIFFUSION

* *

Sources for Further Reading:

1. Shermon, P.G., Diffusion in Solids, McGraw-Hill (1963).
2. Shaw, D., Atomic Diffusion in Semiconductors, Plenum (1973).
3. Park, G.S., Diffusion in Polymers, Academic Press (1968).
4. Ruoff, A.L., Materials Science, Prentice-Hall (1973).

* *

1. DIFFUSION

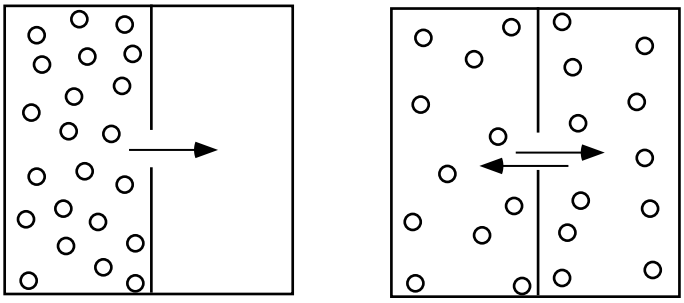

Figure 1 Mass transport, diffusion as a consequence of existing spacial differences in concentration.

At any temperature different from absolute zero all atoms, irrespective of their state of aggregation (gaseous, liquid or solid), are constantly in motion. Since the movement of particles is associated with collisions, the path of a single particle is a zigzag one. However, an aggregation of “diffusing” particles has an observable drift from places of higher to places of lower concentration (fig. 1). For this reason diffusion is known as a transport phenomenon.

In each diffusion reaction (heat flow, for example, is also a diffusion process), the flux (of matter, heat, electricity, etc.) follows the general relation:

Flux = (conductivity) x (driving force)

In the case of atomic or molecular diffusion, the “conductivity” is referred to as the *diffusivity* or the *diffusion constant*, and is represented by the symbol D. We realize from the above considerations that this diffusion constant (D) reflects the mobility of the diffusing species in the given environment and accordingly assumes larger values in gases, smaller ones in liquids, and extremely small ones in solids.

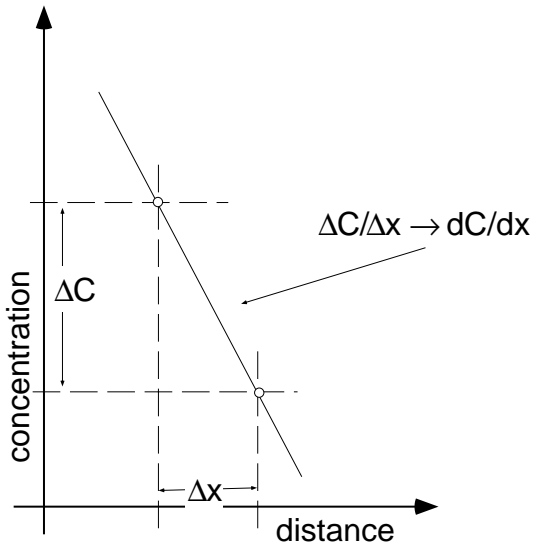

Figure 2 Concentration gradient (constant) in the x direction

The “driving force” for many types of diffusion is the existence of a *concentration gradient*. The term “gradient” describes the variation of a given property as a function of distance in the x-direction. If a material exhibits a linear variation of concentration with distance in the x-direction, we speak of a constant concentration gradient in the x-direction. The gradient itself is the rate of change of the concentration with distance (dc/dx), which is the same as the slope of a graph of concentration vs. position ($\Delta c/\Delta x$) (see fig. 2).

Steady State and Nonsteady Diffusion

Diffusion processes may be divided into two types: (a) steady state and (b) nonsteady state. Steady state diffusion takes place at a constant rate - that is, once the process starts the number of atoms (or moles) crossing a given interface (the flux) is constant with time. This means that throughout the system dc/dx = constant and dc/dt = 0.

Nonsteady state diffusion is a time dependent process in which the rate of diffusion is a function of time. Thus dc/dx varies with time and $dc/dt \neq 0$. Both types of diffusion are described quantitatively by Fick's laws of diffusion. The first law concerns both steady state and nonsteady state diffusion, while the second law deals only with nonsteady state diffusion.

2. STEADY STATE DIFFUSION (FICK'S FIRST LAW)

On the basis of the above considerations, *Fick's First Law* may be formulated as:

$$J = -D\left(\frac{dc}{dx}\right)$$

In words: The diffusive flux is proportional to the existing concentration gradient.

The negative sign in this relationship indicates that particle flow occurs in a "down" gradient direction, i.e. from regions of higher to regions of lower concentration. The flux J can be given in units of atoms/cm^{2}s, moles/cm^{2}s, or equivalents. Correspondingly, the diffusivity (D) will assume the dimensions cm^2/s, as can be seen from a dimensional analysis:

$$J\left(\frac{\text{moles}}{\text{cm}^2\text{s}}\right) = -D\left(\frac{dc}{dx}\right)\left(\frac{\text{moles}\cdot\text{cm}^{-3}}{\text{cm}}\right)$$

Thus: $D = \text{cm}^2/\text{s}$

Like chemical reactions, diffusion is a thermally activated process and the temperature dependence of diffusion appears in the diffusivity as an "Arrhenius-type" equation:

$$D = D_o e^{-E_a/RT}$$

where D_o (the equivalent of A in the previously discussed temperature dependence of the rate constant) includes such factors as the jump distance, the vibrational frequency of the diffusing species and so on. Selected values of D, D_o and E_a are given in Table 1 (a) and (b).

TABLE 1

(a) Selected Values of Diffusion Constants (D)

Diffusing Substance	*Solvent*	*T (°C)*	*D ($cm^2 \cdot s^{-1}$)*
Au	Cu	400	5×10^{-13}
Cu (Self-Diffusing)	(Cu)	650	3.2×10^{-12}
C	Fe (FCC)	950	10^{-7}
Methanol	H_2O	18	1.4×10^{-5}
O_2	Air	0	0.178
H_2	Air	0	0.611

(b) Selected Values of D_o and E_a for Diffusion Systems

Solute	*Solvent (host structure)*	*D_o, cm^2s*	*E_a, kJoules/mole*
1. Carbon	fcc iron	0.2100	142
2. Carbon	bcc iron	0.0079	76
3. Iron	fcc iron	0.5800	285
4. Iron	bcc iron	5.8000	251
5. Nickel	fcc iron	0.5000	276
6. Manganese	fcc iron	0.3500	283
7. Zinc	copper	0.0330	159
8. Copper	aluminum	2.0000	142
9. Copper	copper	11.0000	240
10. Silver	silver	0.7200	188

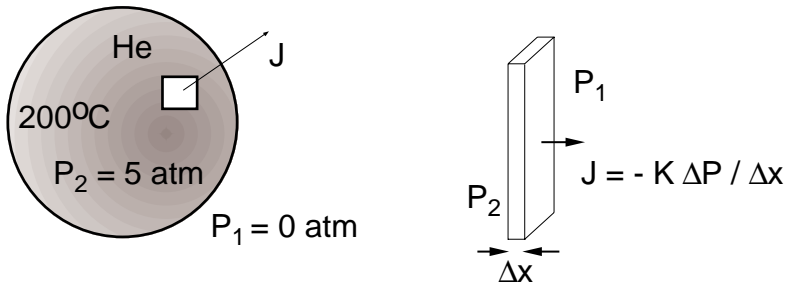

Figure 3 Conditions for outdiffusion of He from a glass bulb.

A typical application of Fick's first law: Determine the rate at which helium (He), held at 5 atm and 200°C in a Pyrex glass bulb of 50 cm diameter and a wall thickness (x) of 0.1 cm, diffuses through the Pyrex to the outside. Assume that the pressure outside the tube at all times remains negligible (see fig. 3). (For the diffusion of gases it is

customary, although not necessary, to replace the diffusion constant D with the Permeation constant K, normally given in units of $cm^2/s{\cdot}atm$. Using the gas laws, K is readily converted to D if so desired.)

In the present system

$$K = 1 \times 10^{-9}\ cm^2/s{\cdot}atm$$

We can now set up the diffusion equation:

$$J = -K\left(\frac{dP}{dx}\right)$$ (and operate with pressures instead of concentrations)

We may now formally separate the variables and integrate:

$$Jdx = -KdP$$

$$\int_{x=0}^{x=0.1} Jdx = -\int_{p_2=5}^{p_1=0} KdP$$

$$J = K\,\frac{5.0}{0.1}$$

We can forego the integration since (dP/dx) = (ΔP/Δx) and we may immediately write:

$$J\ (\text{total}) = -K\frac{\Delta P}{\Delta x} \times A = 5 \times 10^{-8} \times 7.9 \times 10^{3}$$

$$\boxed{J = 3.9 \times 10^{-4}\ ??}$$

The units of the flux may be obtained from a dimensional analysis:

$$J = -K \times \frac{\Delta P}{\Delta x} \times A = \frac{cm^2}{s \cdot atm}\ \frac{atm}{cm}\ \frac{cm^2}{1} = \boxed{\frac{cm^3}{s}}$$

The total flux is 3.9×10^{-4} cm^3/s (with the gas volume given for 0°C and 1 atm). If the total gas flow by diffusion were to be determined for a specified time interval, the volume would be multiplied by the indicated time.

3. NONSTEADY STATE DIFFUSION (FICK'S SECOND LAW)

The quantitative treatment of nonsteady state diffusion processes is formulated as a partial differential equation. It is beyond the scope of 3.091 to treat the equations in detail but we can consider the second law qualitatively and examine some relevant solutions quantitatively.

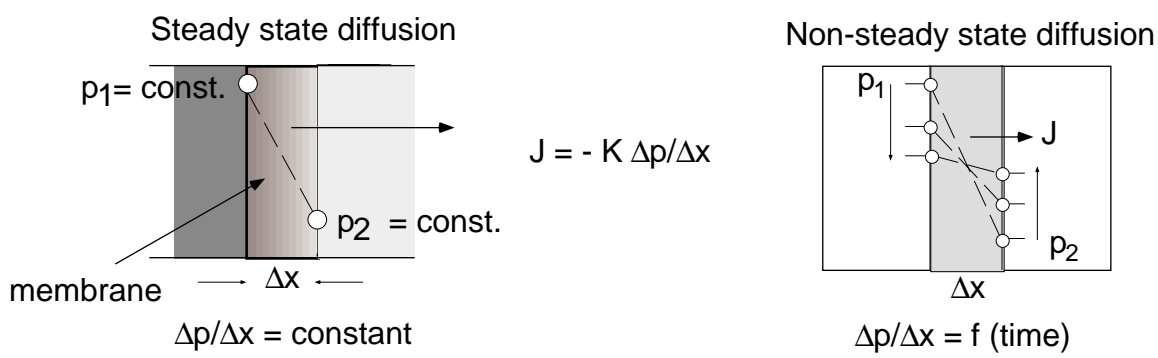

Figure 4 Steady state and Non-steady state diffusion

The difference between steady state and nonsteady state diffusion conditions can readily be visualized (fig. 4). In the first case we have, for example, the diffusion of gas

from an infinite volume (P_1 const) through a membrane into an infinite volume (P_2 const). The pressure gradient across the membrane remains constant as does the

diffusive flux. In the second case we deal with diffusion from a finite volume through a membrane into a finite volume. The pressures in the reservoirs involved change with time as does, consequently, the pressure gradient across the membrane.

(You are not required to be familiar with the following derivation of the Second Fick's Law, but you must know its final form.)

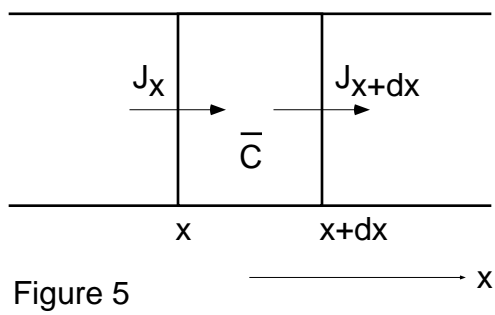

Figure 5

Consider a volume element (between x and x+dx of unit cross sectional area) of a membrane separating two finite volumes involved in a diffusion system (fig. 5). The flux of a given material into the volume element minus the flux out of the volume element equals the rate of accumulation of the material into this volume element:

$$J_x - J_{x+dx} = \frac{\partial \bar{c}}{\partial t}\, dx$$

[$\bar{c}$ is the average concentration in the volume element and $\bar{c}dx$ is the total amount of the diffusing material in the element at time (t).]

Using a Taylor series we can expand J_{x+dx} about x and obtain:

$$J_{x+dx} = J_x + \frac{\partial J_x}{\partial x}\, dx + \frac{\partial^2 J_x}{\partial x^2}\, \frac{dx^2}{2} + \ldots$$

Accordingly, as $dx \to 0$:

$$\frac{\partial}{\partial x}\left(D\, \frac{\partial c}{dx}\right) = \frac{\partial c}{\partial t}$$

and if D does not vary with x (which is normally the case) we have the formulation of Fick's Second Law:

$$\frac{\partial c}{\partial t} = D\, \frac{\partial^2 c}{\partial x^2} \qquad \text{(Fick's Second Law)}$$

In physical terms this relationship states that the rate of compositional change is proportional to the “rate of change” of the concentration gradient rather than to the concentration gradient itself.

The solutions to Fick’s second law depend on the boundary conditions imposed by the particular problem of interest. As an example, let us consider the following problem (encountered in many solid state processes):

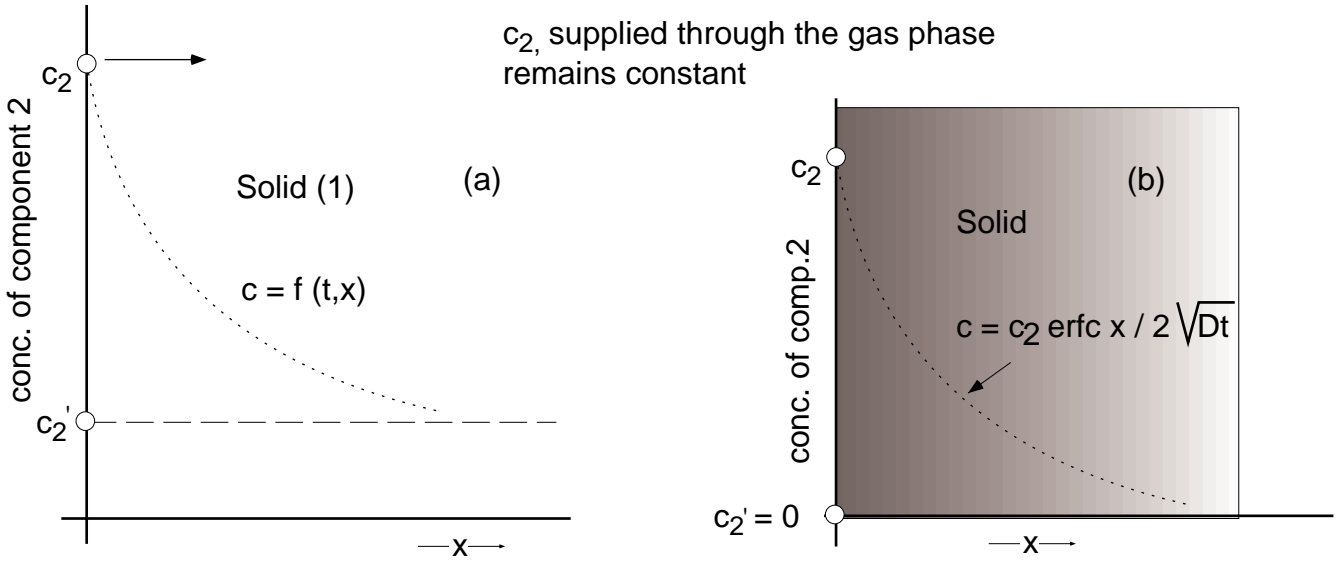

Figure 6 Diffusion at constant surface concentration ; bulk concentration of component 2 at start of diffusion is $c_{2'}$ (in a) and is zero (in b).

A frequently encountered situation is the diffusion of a component 2 into an infinite region of a material 1 (fig. 6) [planar diffusion of doping elements into semiconductors

for the generation of junction devices (p-n junctions, junction transistors)]. The boundary conditions are: the concentration of component (2) at the surface of the solid phase (x=0) remains constant at c_2 and the concentration of component (2) in the solid prior to diffusion is uniformly $c_{2'}$ (a). Under these boundary conditions the solution to Fick’s second law assumes the form:

$$\frac{c_2 - c}{c_2 - c_{2'}} = \operatorname{erf}\left(\frac{x}{2\sqrt{Dt}}\right)$$

If no component (2) is originally in the solid matrix (1) (b), the above solution is simpler:

$$\frac{c_2 - c}{c_2} = \text{erf}\left(\frac{x}{2\sqrt{Dt}}\right)$$

$$1 - \frac{c}{c_2} = \text{erf}\left(\frac{x}{2\sqrt{Dt}}\right)$$

$$\frac{c}{c_2} = 1 - \text{erf}\left(\frac{x}{2\sqrt{Dt}}\right)$$

$$\frac{c}{c_2} = \text{erfc}\left(\frac{x}{2\sqrt{Dt}}\right)$$

$$c = c_2\ \text{erfc}\left(\frac{x}{2\sqrt{Dt}}\right)$$

An analysis shows that the last form of the solution to Fick's law relates the concentration (c) at any position (x) (depth of penetration into the solid matrix) and time (t) to the surface concentration (c_2) and the diffusion constant (D). The terms erf and erfc stand for error function and complementary error function respectively - it is the Gaussian error function as tabulated (like trigonometric and exponential functions) in mathematical tables. Its limiting values are:

$$\text{erf}\ (0) = 0$$
$$\text{erf}\ (\infty) = 1$$
$$\text{erf}\ (-\infty) = -1$$

And for the complementary error function:

$$\text{erfc} = (1 - \text{erf})$$

Another look at the above solution to the diffusion equation shows that the concentration (c) of component (2) in the solid is expressed in terms of the error function of the argument $x/2\sqrt{Dt}$. To determine at what depth a particular concentration (c*) of (2) will appear, we substitute this concentration for (c) and obtain:

$$\frac{c^*}{c_2} = erfc\left(\frac{x}{2\sqrt{Dt}}\right) = K$$

Since the error function is a constant, its argument must also be a constant:

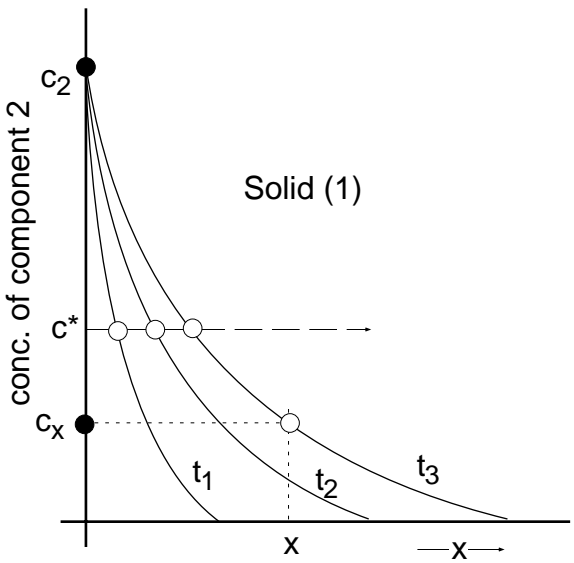

Figure 7 Advance of the concentration front (c*) as a function of trime

$$\frac{x}{2\sqrt{Dt}} = K'$$

Therefore, under the given boundary conditions:

$$x = K' \; 2\sqrt{Dt}$$

$$x = K' \; '\sqrt{Dt}$$

$$x \propto \sqrt{t}$$

The depth of penetration of a specified concentration is found to be proportional to the square root of the time of diffusion.

4. SELF-DIFFUSION

As previously indicated, the thermal motion of atoms in a lattice is a random process and as such will lead to local displacements of individual atoms. This random movement of atoms within a lattice (self-diffusion), which is not associated with any existing concentration gradients, can be readily demonstrated with the aid of “radioactive elements”. For example, nickel appears in nature in the form of several “stable isotopes”:

$$Ni_{28}^{58},\ Ni_{28}^{60},\ Ni_{28}^{61},\ Ni_{28}^{62} \text{ and } Ni_{28}^{64}$$

If Ni_{28}^{58} is irradiated with neutrons in a nuclear reactor, it will capture a neutron and become Ni_{28}^{59} which is radioactive (a radio-isotope).

$$Ni_{28}^{58} + n \rightarrow Ni_{28}^{59} \rightarrow Co_{27}^{59} + \gamma + \beta$$

Nickel 59 is characterized by its instability which leads to the emission of β and γ radiation, with a half-life of 8×10^4 years. Since this radiation can be measured by appropriate radiation detectors, it is possible to use Ni_{59} as a “tracer element” for studies of self-diffusion.

The radioactive nickel (which is identical to ordinary nickel with the exception of its radioactive properties) is electroplated onto normal nickel. This specimen is subsequently placed into a furnace and heated up to close to its melting point for an extended period of time. After removing the specimen, it is sectioned into slices parallel to the surface which contained the radioactive tracer element. With the aid of a radiation detector it can now be shown that the Ni_{59}, which originally was only at the surface, has diffused into the bulk material while simultaneously some bulk nickel has counter-diffused in the other direction. If this sample is heat-treated for a much longer time, sectioning and counting will reveal a completely uniform distribution of the radio-tracer element. It can thus be shown that self-diffusion does occur in solids, and quantitative measurements with tracer elements even permit the determination of self-diffusion coefficients.

5. DIFFUSION MECHANISMS

The diffusion process in interstitial solid solutions, like that of carbon in iron, can readily be understood as a result of considerable differences in atomic diameters. However, the fact that Au diffuses faster in Pb than NaCl diffuses in water at 15°C cannot be readily explained. The magnitude of the observed activation energy indicates that a

mechanism whereby atoms simply change places with each other has to be excluded. More reasonable mechanisms were suggested by Frenkel and Schottky. They proposed the existence of point defects (vacancies) in crystals which provide a mechanism by which atoms can move (diffuse) within a crystal. The concentration of such vacancies, as you recall, can be calculated from simple statistical calculations.

In most solids we are not dealing with single crystals but rather with polycrystalline materials which contain a large number of grain boundaries (internal surfaces). As expected, the rate of diffusion along grain boundaries is much higher than that for volume diffusion ($D_{volume} < D_{g\text{-}boundary}$). FInally, surface diffusion, which takes place on all external surfaces, is even higher ($D_{volume} < D_{g\text{-}boundary} < D_{surface}$). The respective activation energies for diffusion are:

$$E_a \text{ surface} < E_a \text{ grain boundary} < E_a \text{ volume}$$

Diffusion in Non-Metals

In non-metallic systems diffusion takes place by the same mechanisms as in metallic systems. Oxygen, for example, diffuses through many oxides by vacancy migration. In crystalline oxides and in silicate glasses as well, it is found that oxygen diffuses much more rapidly than the metallic ion. In glasses containing alkali atoms (Na^+, K^+), the respective rates of diffusion are:

$$D_{alkali} > D_{oxygen} > D_{silicon}$$

corresponding to differences in bonding strengths. In polymer materials diffusion requires the motion of large molecules since intramolecular bonding is much stronger than intermolecular bonding. This fact explains that the diffusion rates in such materials are relatively small.

Gaseous Diffusion in Solids

Some gases, like hydrogen and helium, diffuse through some metals with ease even at room temperature. Helium, for example, will diffuse through quartz and steel and limits

the ultimate vacuum obtainable in ultra-high vacuum systems. Hydrogen similarly diffuses readily through Ni at elevated temperatures. H_2 also diffuses at high rates through palladium - a phenomenon which is used extensively for hydrogen purification since that material is impervious to other gases.

TABLE 2

The Error Function

z	*erf(z)*	*z*	*erf(z)*
0	0	0.85	0.7707
0.025	0.0282	0.90.	0.7970
0.05	0.0564	0.95	0.8209
0.10	0.1125	1.0	0.8427
0.15	0.1680	1.1	0.8802
0.20	0.2227	1.2	0.9103
0.25	0.2763	1.3	0.9340
0.30	0.3286	1.4	0.9523
0.35	0.3794	1.5	0.9661
0.40	0.4234	1.6	0.9763
0.45	0.4755	1.7	0.9838
0.50	0.5205	1.8	0.9891
0.55	0.5633	1.9	0.9928
0.60	0.6039	2.0	0.9953
0.65	0.6420	2.2	0.9981
0.70	0.6778	2.4	0.9993
0.75	0.7112	2.6	0.9998
0.80	0.7421	2.8	0.9999

SOURCE: The values of erf(z) to 15 places, in increments of z of 0.0001, can be found in the Mathematical Tables Project, “Table of Probability Functions . . .”, vol. 1, Federal Works Agency, Works Projects Administration, New York, 1941. A discussion of the evaluation of erf(z), its derivatives and integrals, with a brief table is given by H. Carslaw and J. Jaeger, in Appendix 2 of “Conduction of Heat in Solids”, Oxford University Press, Fair Lawn, NJ, 1959.

EXERCISE FOR THE IDLE MIND

1. Aluminum is to be diffused into a silicon single crystal. At what temperature will the diffusion constant (D) be 5×10^{-11} cm^2/s? (Given: E_A = 315 kJ/mole and D_o = 1.70 cm^2/s.)

2. The diffusion constant of lithium in silicon is 10^{-5} cm^2/s at 1100°C and 10^{-6} cm^2/s at 692°C. What are the values of E_A and D_o for diffusion of Li in silicon?

3. We know that in some nuclear reactors the probability of "fission" increases with decreasing velocity of neutrons. For this reason we use, for example, graphite to "moderate" (slow down) neutrons; the neutrons diffuse through the graphite matrix and by collision are gradually slowed down. Do you expect the diffusion constant (D) of neutrons in graphite to be small (~10^{-15}) or large (~10^{-5}) as in liquids, or even larger? Explain your answer.

4. It is desired to diffuse In into pure silicon such that the In concentration at a depth of 3×10^{-4} cm from the surface will be one-half of the surface concentration. How long should the silicon be in contact with In at 1600K in order to accomplish this diffusion? ($D = 8 \times 10^{-12}$ cm^2/s)

5. A sample of Fe which has been "carburized" (carbon was diffused into it) at 930°C for ten hours has a "carburized" depth of 0.04 cm. How long must this same Fe sample be carburized (exposed to carbon) to produce a carburized depth of 0.08 cm?

6. Suppose the average grain size of a solidified Cu-Ni alloy is 10^{-2} cm. Each grain exhibits a lower Cu composition in the center than on the periphery. *Approximately* how long will it take to eliminate the "coring phenomenon" (make the alloy homogeneous) through high temperature solid state diffusion (by annealing) at 1100°C. Given: D_o = 2.7 cm^2/s and E_A = 235 kJ/mole.

7. Indium (In) is to be diffused into pure silicon such that the In concentration at a depth (x) of 2.3×10^{-4} cm below the surface will be one-half of the surface concentration (maintained constant throughout diffusion). How long must diffusion be conducted at 1600K if $D = 8 \times 10^{-12}$ cm^2/s?

8 Ga is diffused into a thick slice of silicon at a temperature of 1100°C for three (3) hours. What is, after that time, the Ga concentration (Ga/cm^3) at a depth of: (a) 1×10^{-4} cm and (b) 3×10^{-4} cm? (A constant Ga source is used at the surface, $C_o = 10^{18}/cm^3$; $D_{1100°C} = 7 \times 10^{-13}$ cm^2/s.)

9. Determine the time of diffusion at 1600°C required to achieve an In (Indium) concentration of $3 \times 10^{17}/cm^3$ at a depth of 8×10^{-4} cm below the surface of a silicon wafer. [C_o (constant) = $10^{18}/cm^3$; $D_{1600°C} = 8 \times 10^{-12}$ cm^2/s.]

10. Indium diffusion into silicon is to proceed at 1600°C until the In concentration at a depth of 10^{-3} cm is one-half of C_o (the constant surface concentration). What is the time of diffusion if $D_{1600°C} = 8 \times 10^{-12}$ cm^2/s?

11. For small values of X the Gaussian error function (erf) can be approximated as erf(X) $\approx$ X. Suppose a silicon wafer is exposed to aluminum vapor at 1300°C and the aluminum begins to diffuse into the silicon. How long will it take for the concentration of Al at a point 0.01 cm below the surface to be 0.35 of that at the surface? ($D_{1300°C} = 10^{-10}$ cm^2/s.)

12. A sample of steel which has been carburized at 930°C for ten (10) hours has a carburized depth of 0.04 cm. How long must this same steel be carburized at the same temperature to produce a carburized depth of 0.08 cm?

13. It is intended to market a new steel for automotive applications. This steel, to be effective, is to have 20% of the surface concentration of Cr at a depth of 0.02 cm below the surface, to be achieved by diffusion at 1000°C. Determine if it is economically feasible to produce this steel, knowing that $D_o = 0.47$ cm^2/s and $E_A = 332$ kJ/mole.

14. Gallium is to be diffused for three hours at a temperature of 1375K into a thick slice of silicon. Given a constant surface concentration of gallium ($C_o = 10^{18}/cm^3$) ($D_{1375} = 5 \times 10^{-13}$ cm^2/sec), after that time what will be the Ga concentration at a depth of (a) 1×10^{-4} cm and (b) 3×10^{-4} cm?

15. A metal exposed to air is found to oxidize according to a linear rate law. Upon addition of aluminum (Al) as an alloying constituent, the same metal oxidizes according to a logarithmic rate law. Explain the oxidation behavior of the pure and the alloyed metal.

16. To increase its corrosion resistance, chromium is diffused into steel at 980°C. If during diffusion the surface concentration (c_s) of chromium remains constant at 100%, how long will it take (in days) to achieve a Cr concentration of 1.8% at a depth of 0.002 cm below the steel surface? ($D_o = 0.54$ cm^2/sec; $E_A = 286$ kJ/mole)